Name_____

Pumpkin Addition

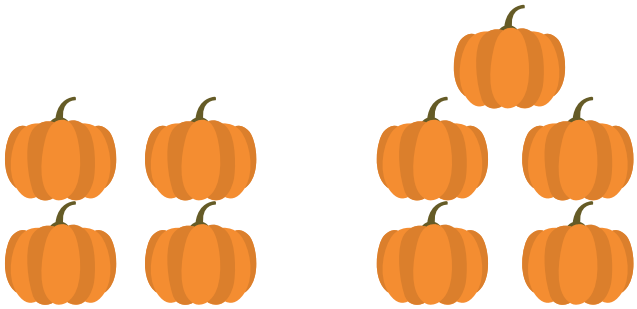

4+5=_____

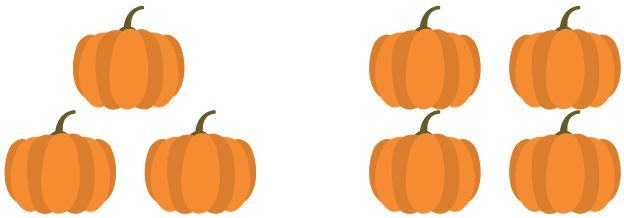

3+4=_____

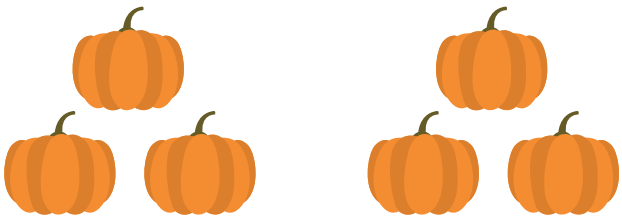

3+3=_____

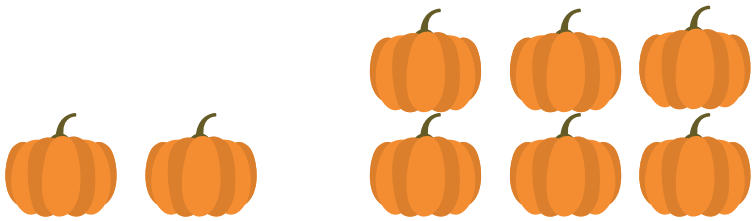

2+6=_____

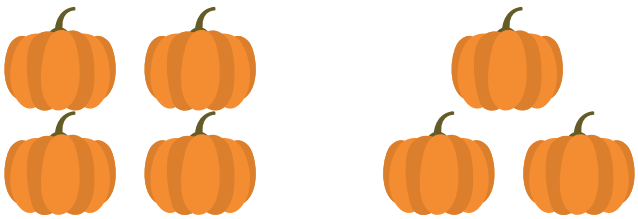

4+3=_____

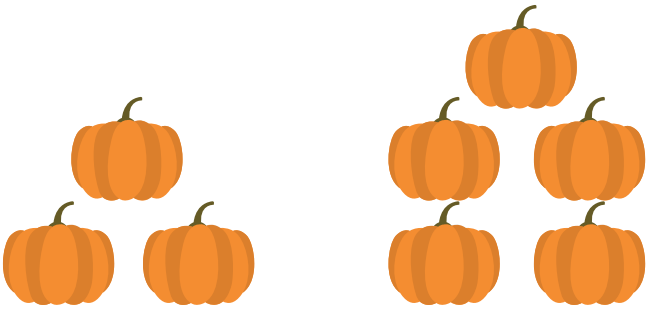

3+5=_____

Name_____

Pumpkin subtraction

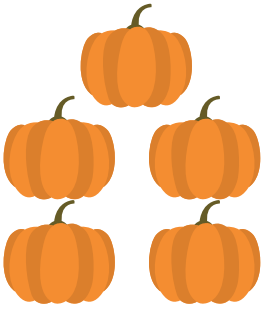

5-4=_____

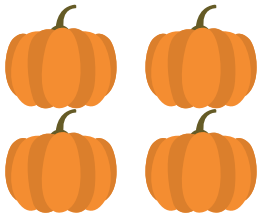

4-3=_____

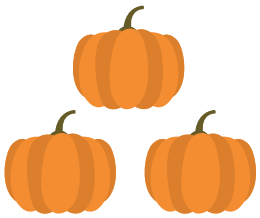

3-3=_____

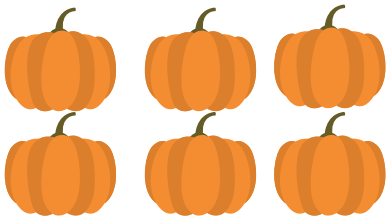

6-2=_____

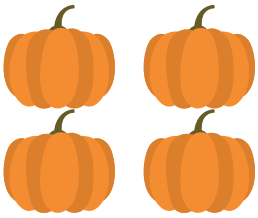

4-1_____

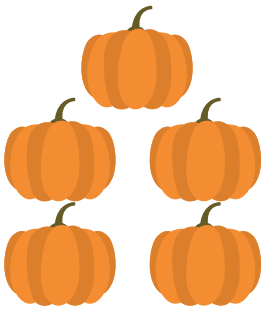

5-3____