Splash Zone Target

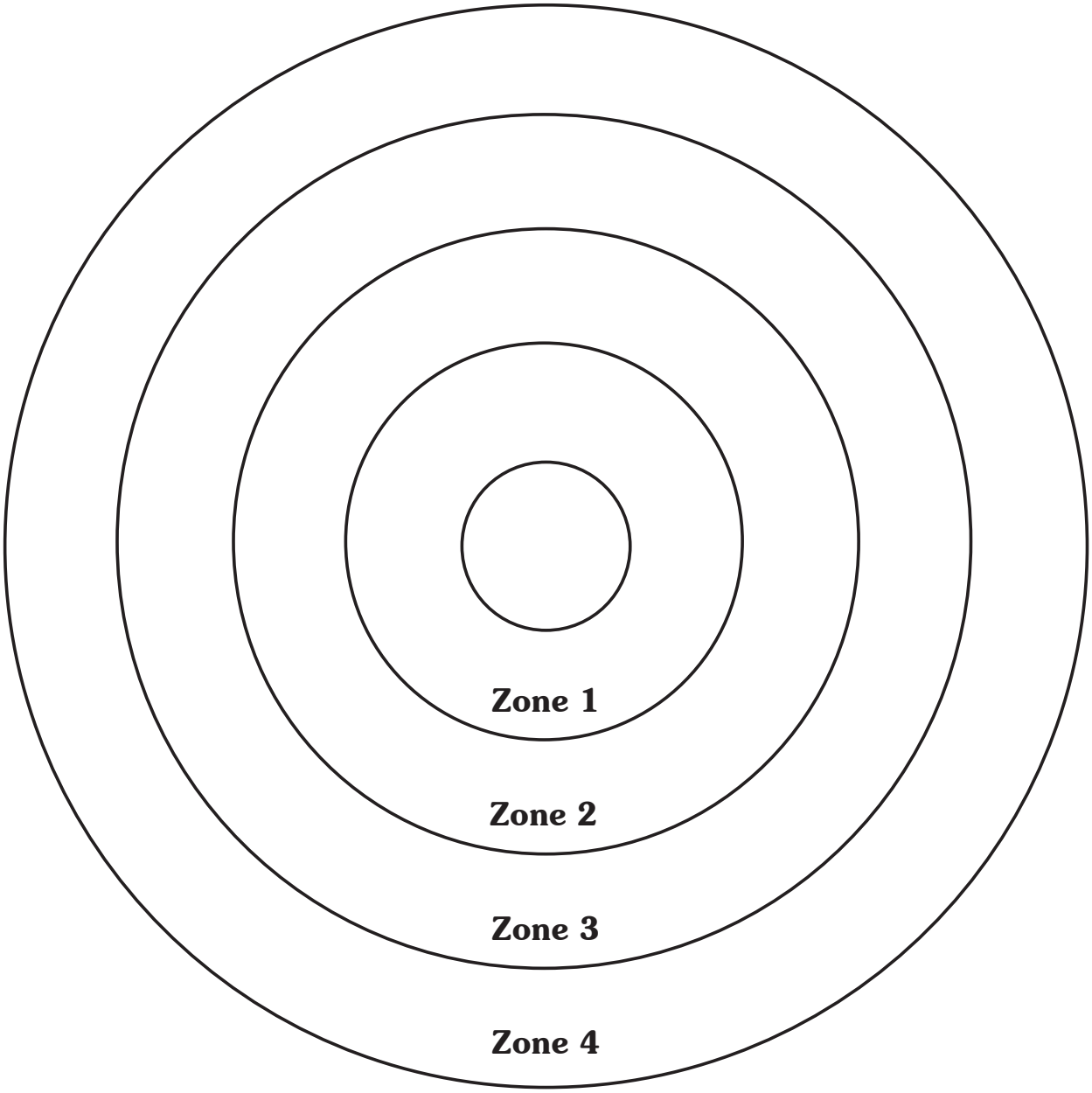

Splash Zone Graph

Number of Drops	Z1	Z2	Z3	Z4	Out of Zone
8					
7					
6					
5					
4					
3					
2					
1					

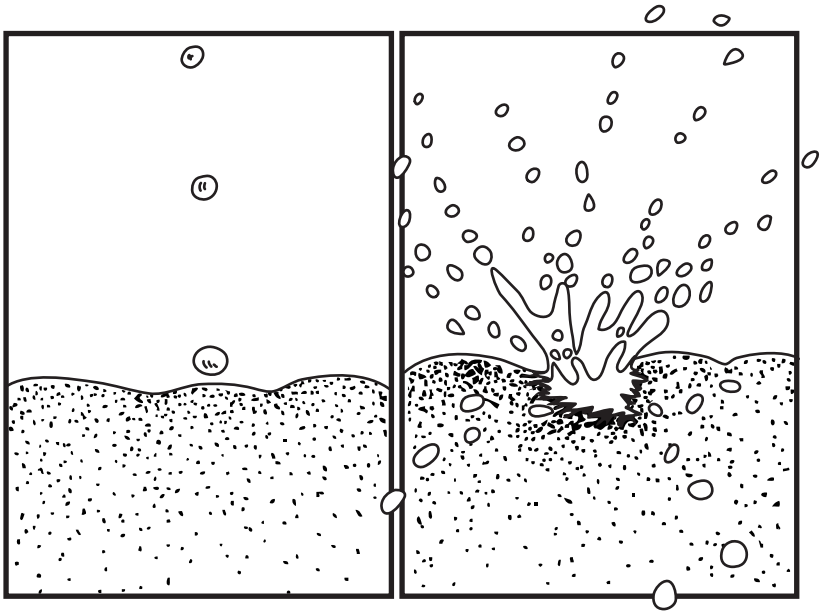

Raindrop Splash

Soils on the Move

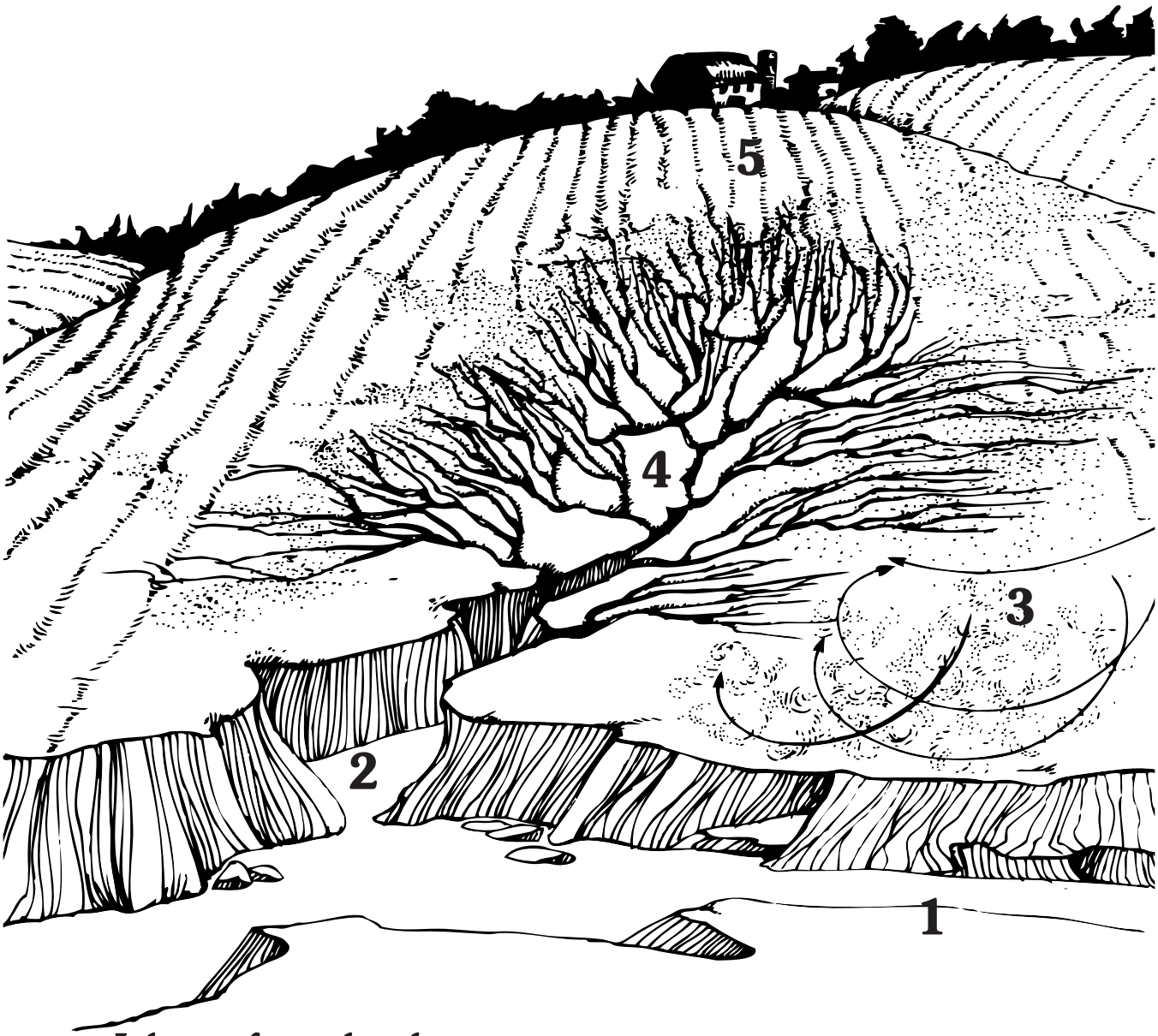

Identify which area is:

____ wind erosion

____ sheet erosion

____ streambank erosion

____ rill erosion

____ gully erosion

Erosion Control Practices

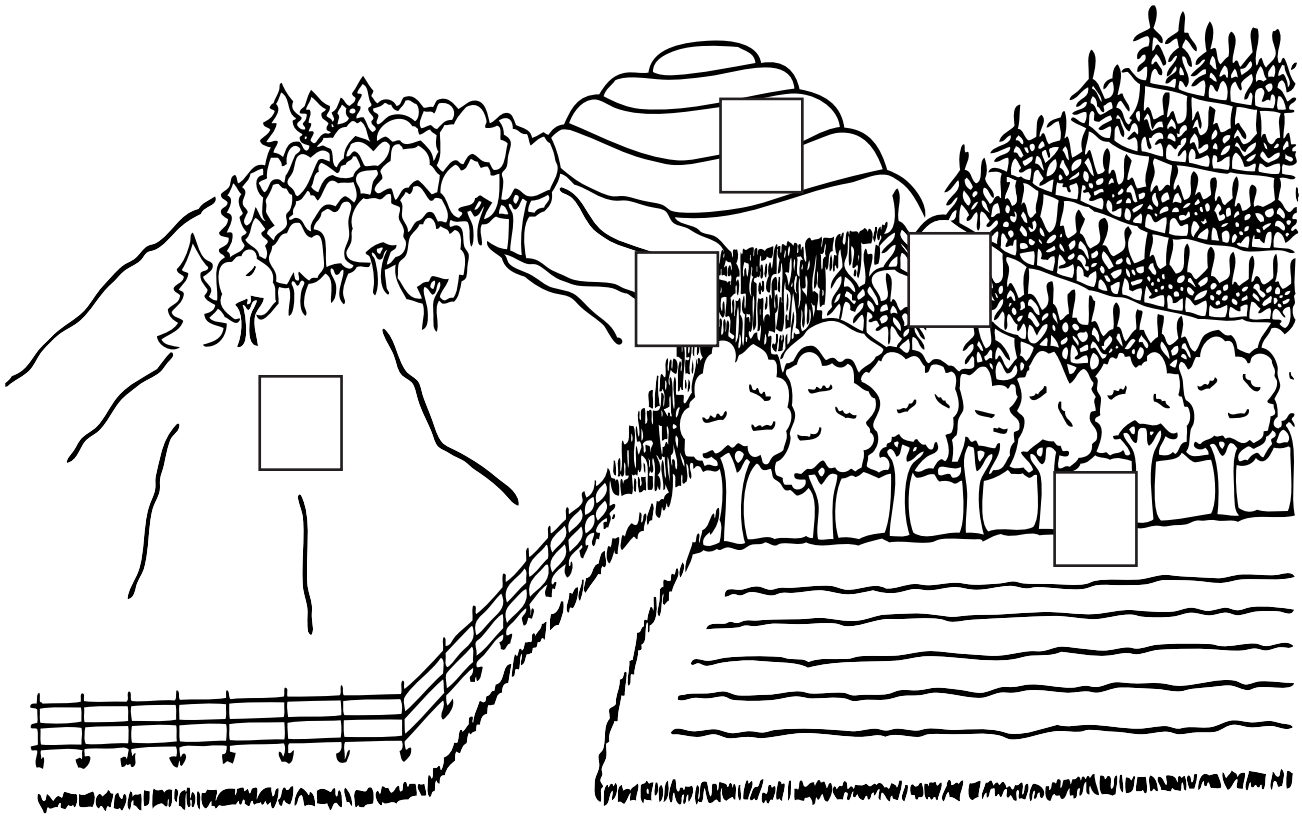

Farmers use several methods to conserve soil. Write the number of the practice below in the correct box in the picture.

1. **Contour Planting**: planting crops around the curve of a hill rather than up and down the hill
2. **Terraces**: wide ridges that go around a hill to prevent water from rushing down the hill too fast
3. **Forest and Grass Areas**: steep hillsides are kept covered in trees or grass rather than being cleared for cropland
4. **Grassed Waterways**: planting grass and not plowing low areas in a field where water usually runs
5. **Windbreak**: rows of trees planted to slow down the wind and prevent soils from blowing